# Rhombus Hexagons

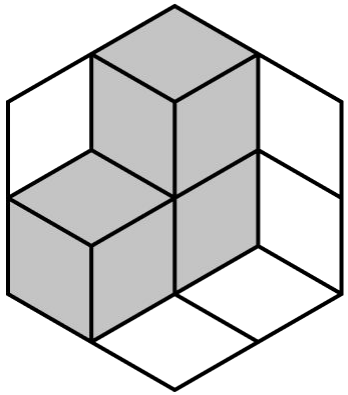

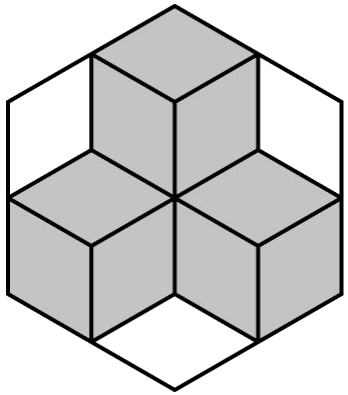

Do you see **cubes** when you look at these rhombus hexagons?

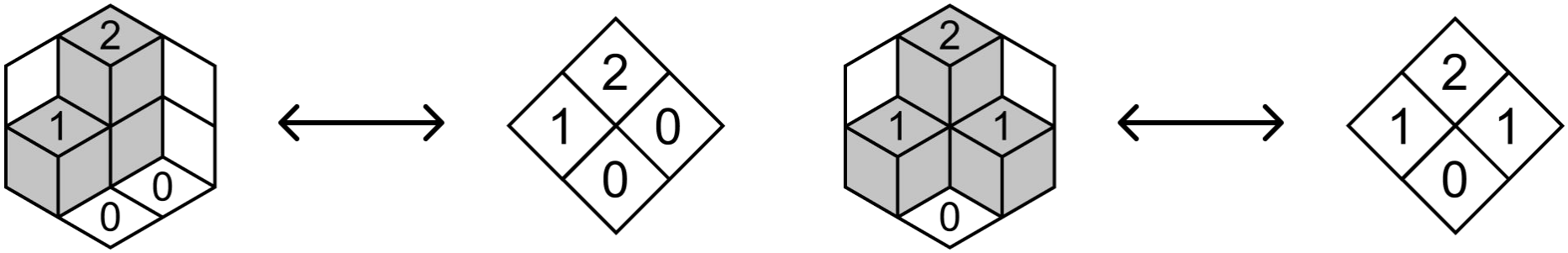

The cubes are in a space with a floor and walls. One way to describe the 3D cube picture is to record the height of the stack on top of each square of the floor:

CENTER FOR SCIENCE & MATH EDUCATION

SF STATE

# Rhombus Hexagons

San Francisco Math Circle

SAN FRANCISCO STATE UNIVERSITY

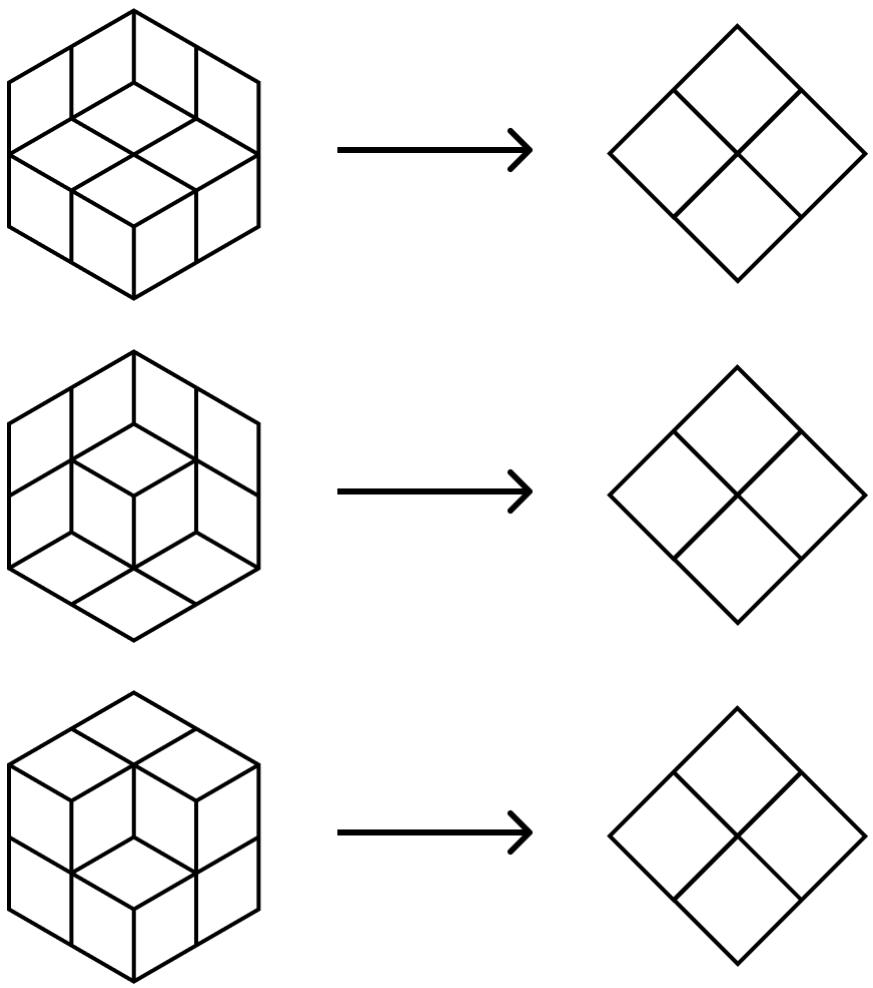

Can you find the cube stacks that go with these rhombus hexagons?

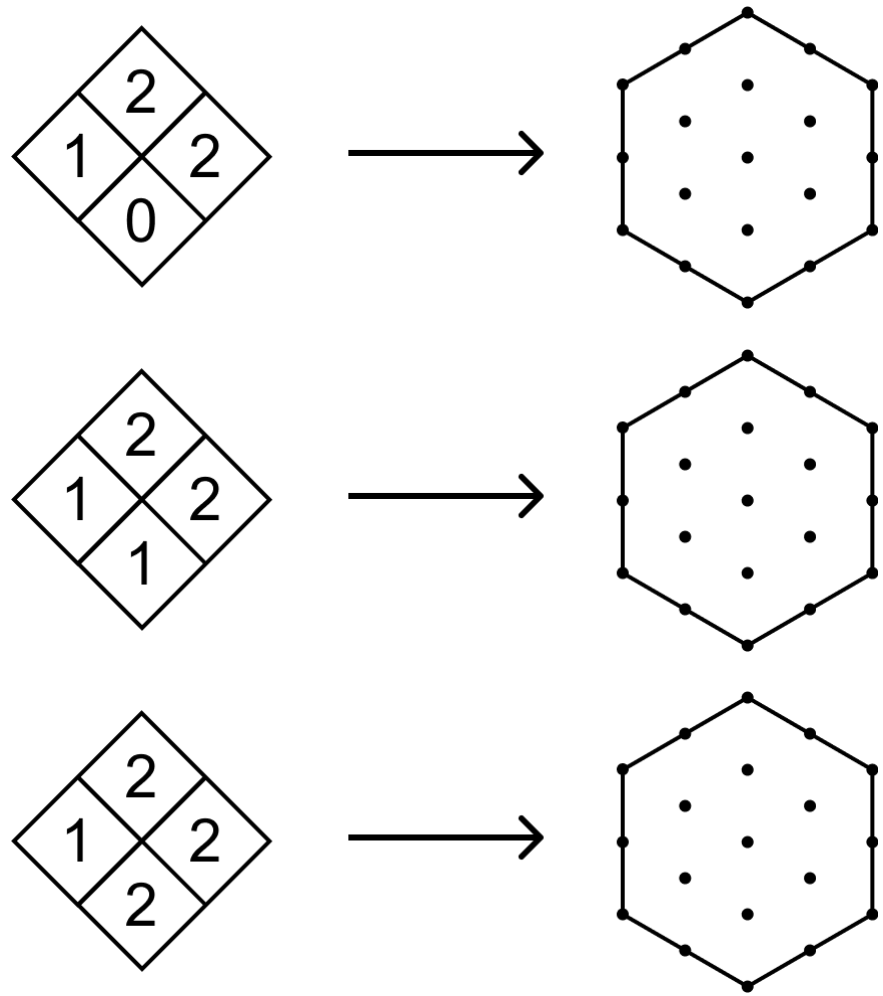

Can you find the rhombus hexagons that go with these cube stacks?